EECS4210 Architecture & Hardware for DSP

Chapter 8

Activities

Instructor: Prof. Peter Lian
Department of Electrical Engineering & Computer Science
Lassonde School of Engineering
York University

Activity 1

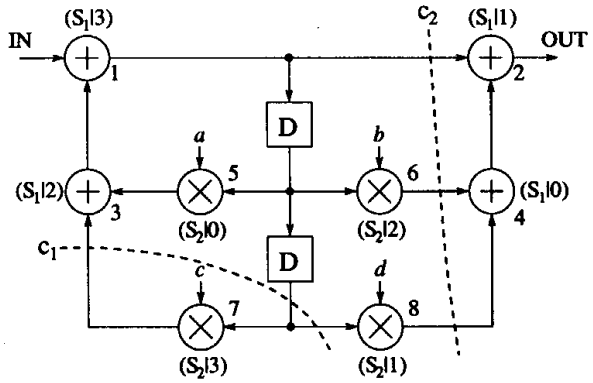

Given the biquad filter below, (1) find folding equations, (2) can it be folded? If not, retiming it.

Activity 1 Solution

$$D_F(U \xrightarrow{e} V) = Nw(e) - P_u + v - u \qquad r(U) - r(V) \le \left\lfloor \frac{D_F(U \xrightarrow{e} V)}{N} \right\rfloor$$

Edge	Folding Equation	Retiming for Folding Constraint
$1 \to 2$	$D_F(1 \to 2) = -3$	$r(1) - r(2) \le -1$
$1 \to 5$	$D_F(1 \to 5) = 0$	$r(1) - r(5) \le 0$
$1 \to 6$	$D_F(1 \to 6) = 2$	$r(1) - r(6) \le 0$
$1 \to 7$	$D_F(1 \to 7) = 7$	$r(1) - r(7) \le 1$
$1 \to 8$	$D_F(1 \to 8) = 5$	$r(1) - r(8) \le 1$
$3 \to 1$	$D_F(3 \to 1) = 0$	$r(3) - r(1) \le 0$
$4 \to 2$	$D_F(4 \to 2) = 0$	$r(4) - r(2) \le 0$
$5 \to 3$	$D_F(5 \to 3) = 0$	$r(5) - r(3) \le 0$
$6 \to 4$	$D_F(6 \to 4) = -4$	$r(6) - r(4) \le -1$
$7 \to 3$	$D_F(7 \to 3) = -3$	$r(7) - r(3) \le -1$
$8 \to 4$	$D_F(8 \to 4) = -3$	$r(8) - r(4) \le -1$

Activity 1 Solution

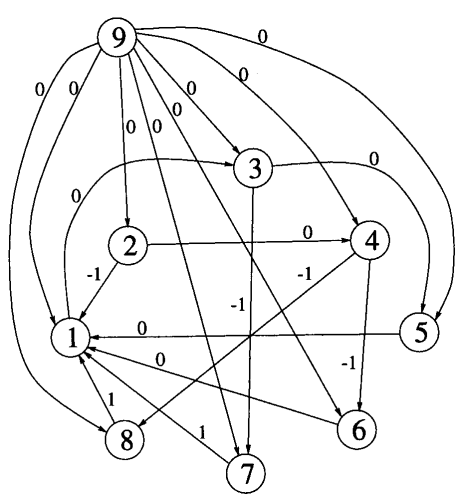

Activity 1 Solution

- One solution is found from the constraint graph using Bellman-Ford Algorithm
- r(1)=-1 r(2)=0 r(3)=-1 r(4)=0
- r(5)=-1 r(6)=-1 r(7)=-2 r(8)=-2

Activity 1 Solution

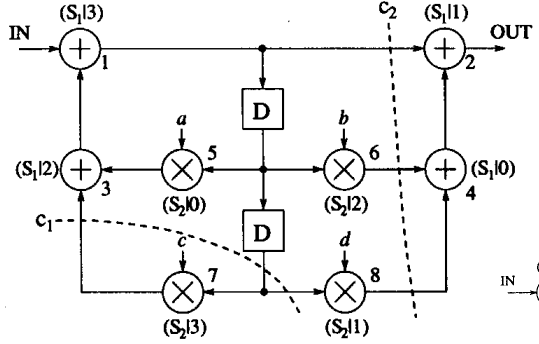

r(1)=-1 r(2)=0 r(3)=-1 r(4)=0
r(5)=-1 r(6)=-1 r(7)=-2 r(8)=-2

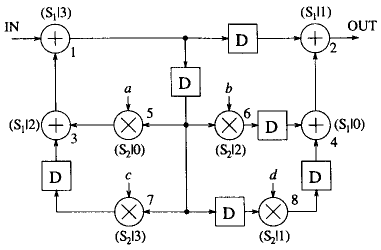

Retimed DFG

Activity 2

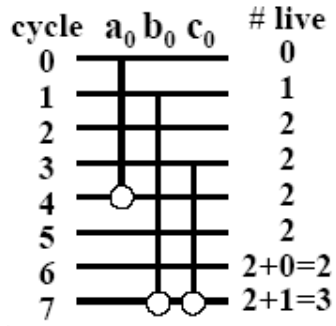

Given the linear lifetime chart below, (1) derive the data allocation using forward-backward register allocation; (2) synthesis the architecture.

Activity 2

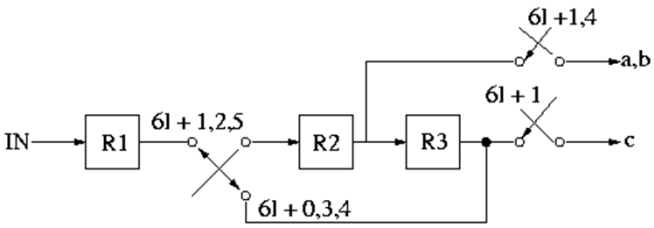

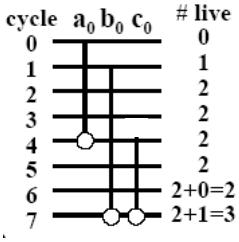

Solution

cycle	input	R1	R2	R3	output
0	a				
1	b	a			
2		b	a		
3			b	a	
4	c			b	
5		c			
6			c		
7				c	c

cycle	input	R1	R2	R3	output
0	a				
1	b	a			
2		b	a		
3			b	a	
4	c		a	b	a
5		c	b		
6			c	b	
7			b	c	b, c